Revision sheet 10 – First Level *

1. Choose two numbers to make 17

2. 6 + ☐ = 12

3. 9 crabs on the rock and 7 in the pool. How many crabs **altogether**?

4. There are 3 dogs in each garden. How many dogs in 5 gardens?

5. 15 subtract 6 =

6. Put these numbers in order, largest first: 17, 35, 99, 103

7. What is half of 12?

8.

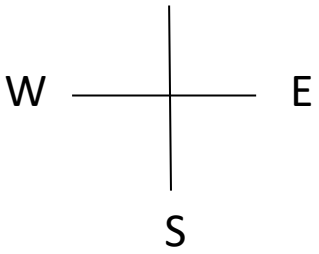

Complete this compass:

9. Double 6

10. 14 divided equally between 2 =

11.

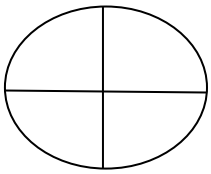

Colour 2/4:

12. $\frac{1}{4}$ of 16 =

13. Complete this sum: _____ + 8 = 20

14. 11 + 3 + 5 =

15. 2 x 7 = 7 x _____

16. Complete this pattern: 20 , 18 , 16 , , , 10 , 8

17. What month comes after October?

18.

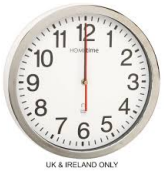

What time does it say on this clock?

19. 8 less than 19=

20. 16 plus 7 =